脳トレ プリント

お金の計算③

なまえ

2つの □ を計算して答えに記入しましょう！

（1）

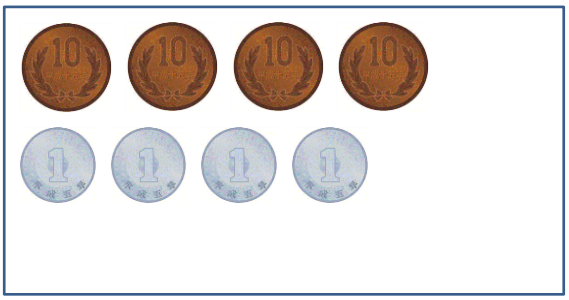

＋

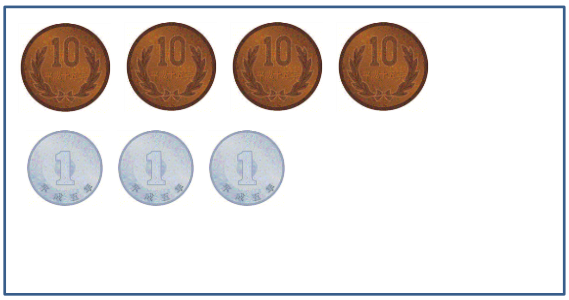

答え　　円

（2）

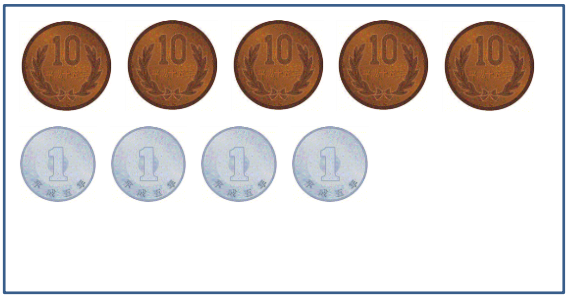

－

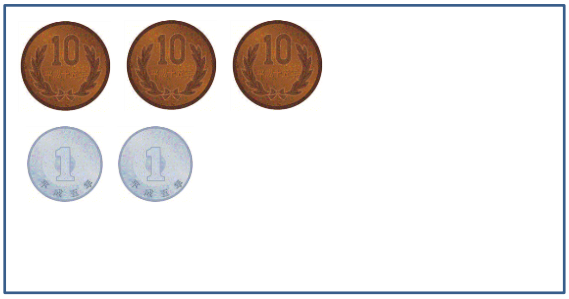

答え　　円

（3）

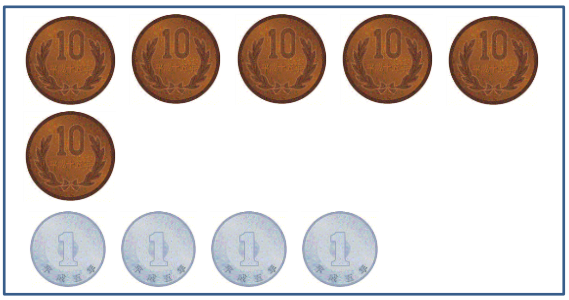

＋

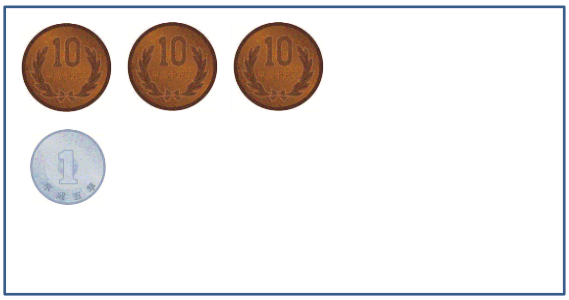

答え　　円

（4）

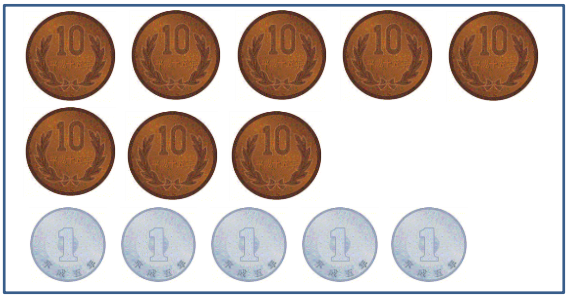

－

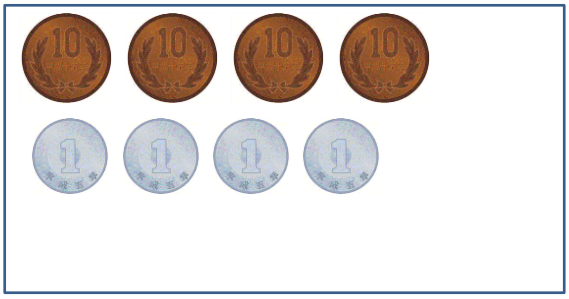

答え　　円